(1-1,000) COUNT

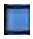

This is called a 1 or a unit

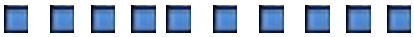

Here are 10 units

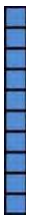

When 10 units are stuck together they are called a 10 bar

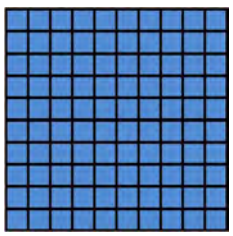

When 10 bars are stuck together they are called a 100 square

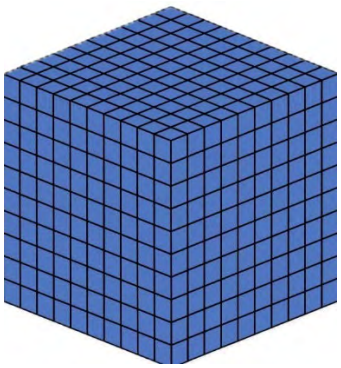

When 10 squares are stuck together they are called a 1,000 cube

(1-1,000) COUNT

100	200	300	400	500	600	700	800	900	1000

Count how many units there are

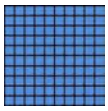	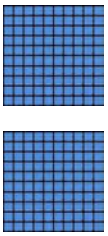	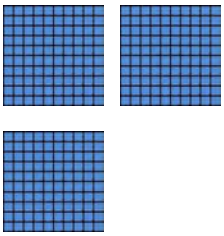	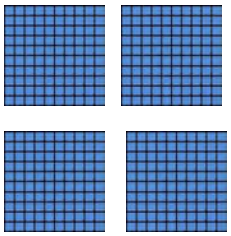
=	=	=	=

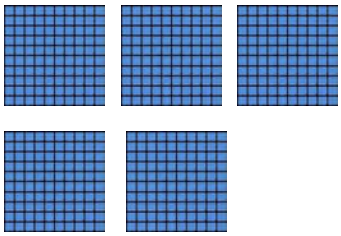	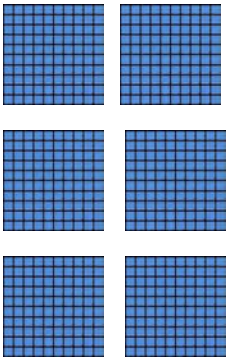	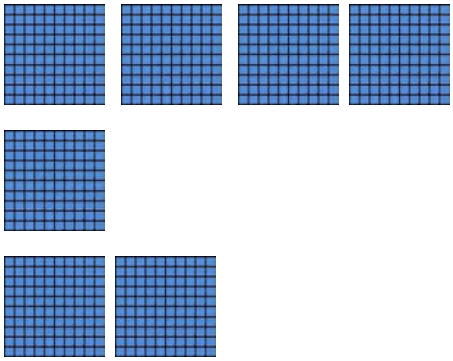
=	=	=

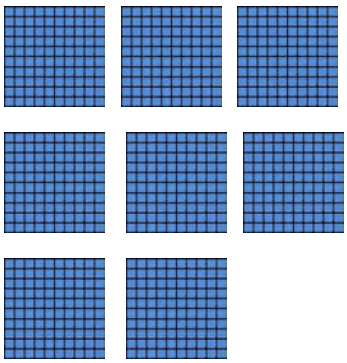	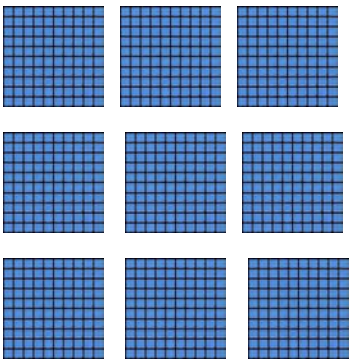	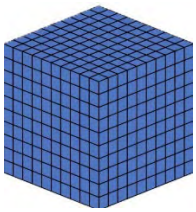
=	=	=

(1-1,000) COUNT

Count how many units there are

Answers

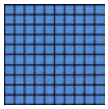	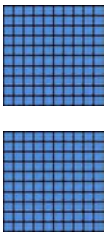	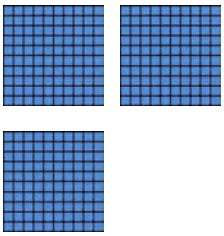	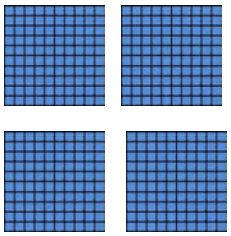
= 100	= 200	= 300	= 400

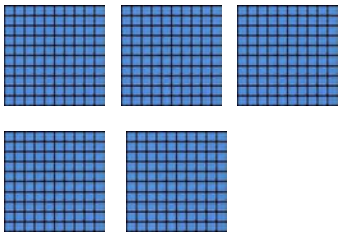	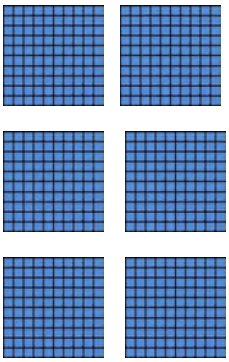	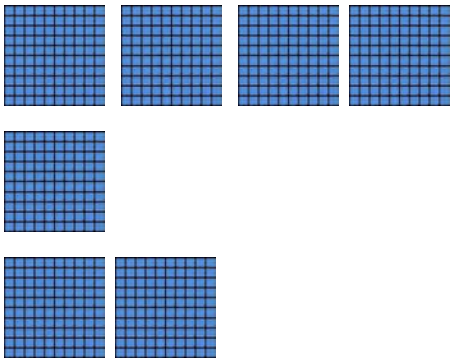
= 500	= 600	= 700

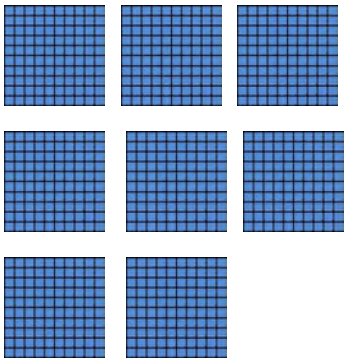	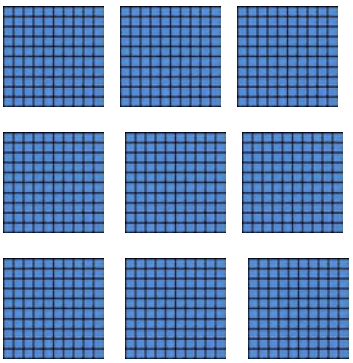	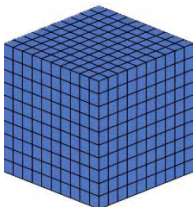
= 800	= 900	= 1,000

(1-1,000) COUNT

100	200	300	400	500	600	700	800	900	1000

Count how many units there are

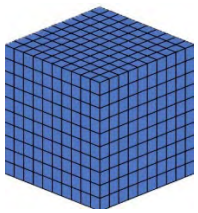	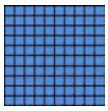	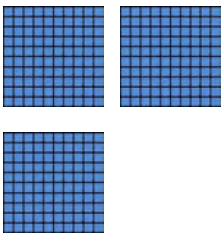	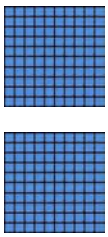
=	=	=	=

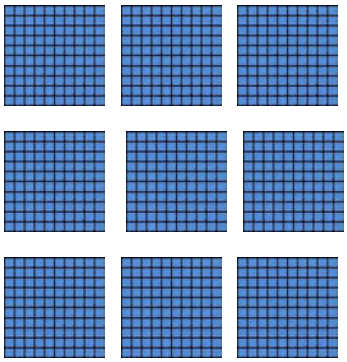	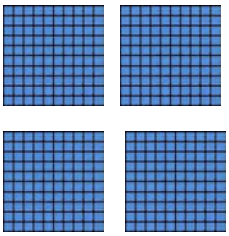	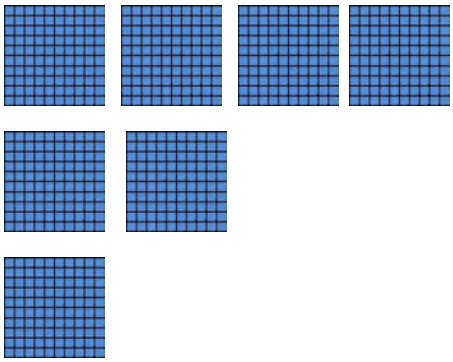
=	=	=

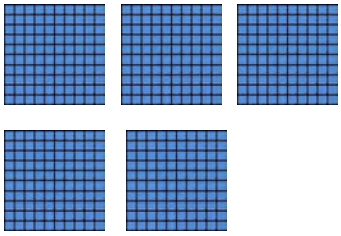	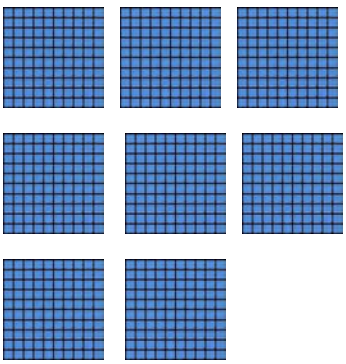	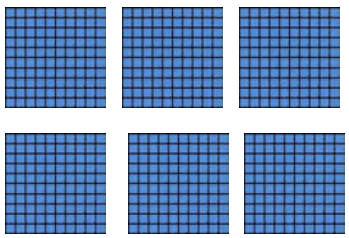
=	=	=

(1-1,000) COUNT

Count how many units there are

Answers

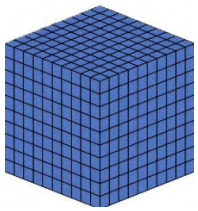	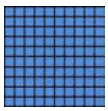	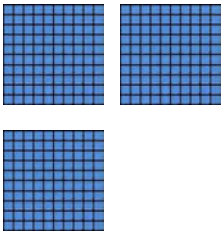	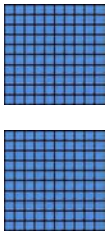
= 1,000	= 100	= 300	= 200

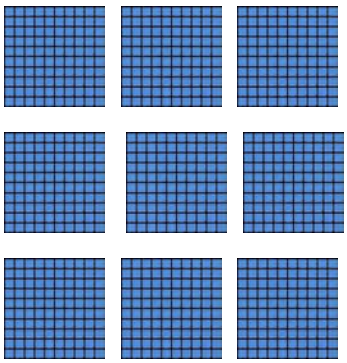	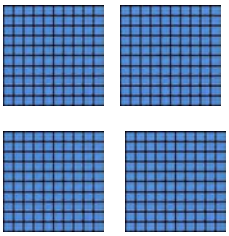	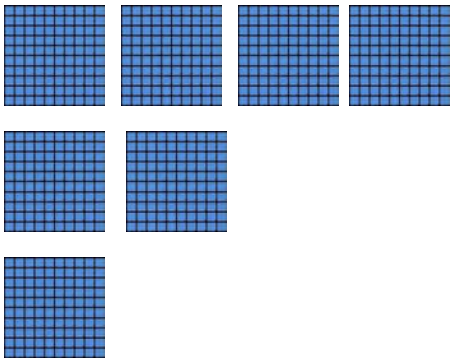
= 900	= 400	= 700

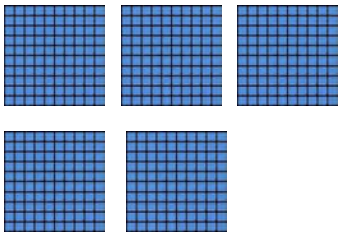	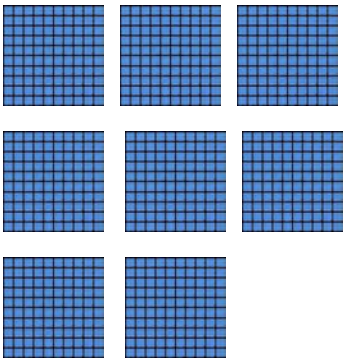	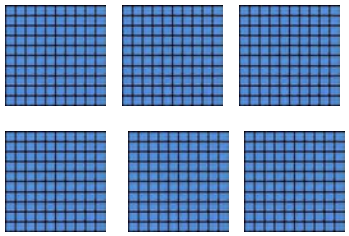
= 500	= 800	= 600

(1-1,000) COUNT

100	110	120	130	140	150	160	170	180	190	200

Count how many units there are

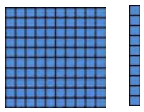	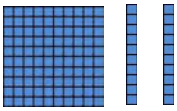	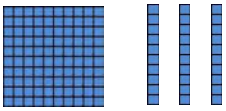	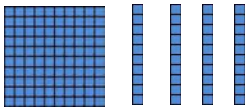
=	=	=	=

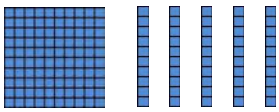	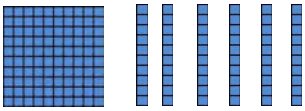	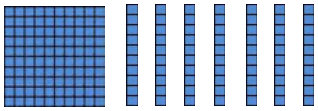
=	=	=

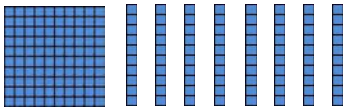	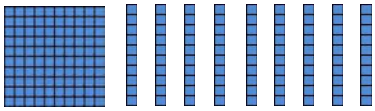	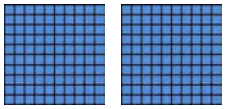
=	=	=

(1-1,000) COUNT

Count how many units there are

Answers

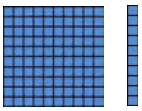	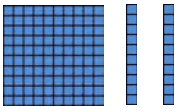	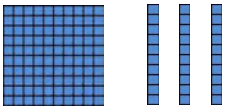	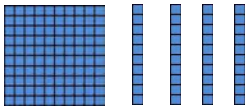
= 110	= 120	= 130	= 140

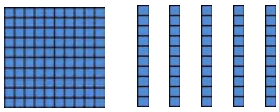	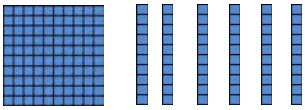	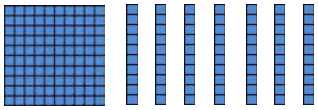
= 150	= 160	= 170

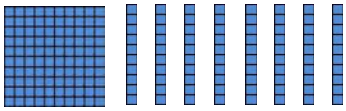	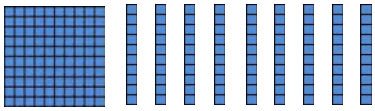	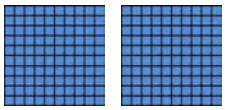
= 180	= 190	= 200

(1-1,000) COUNT

Count how many units there are

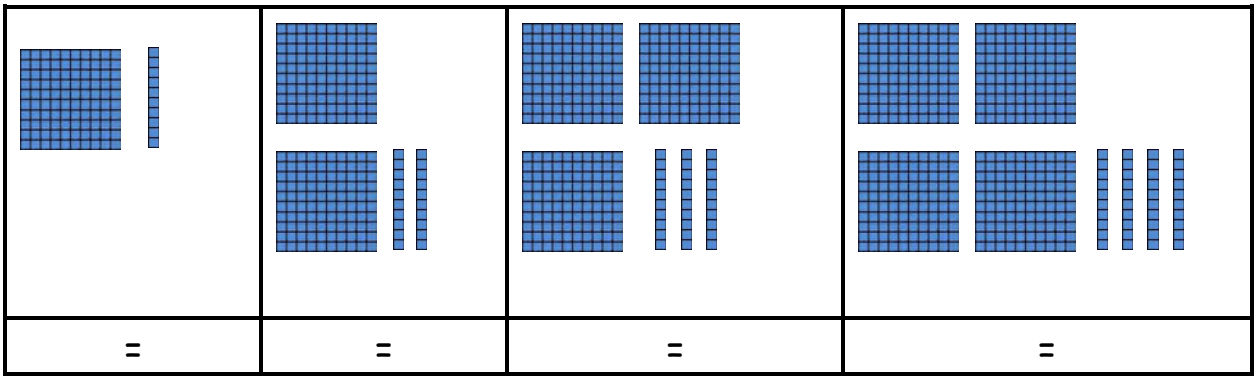

=	=	=	=

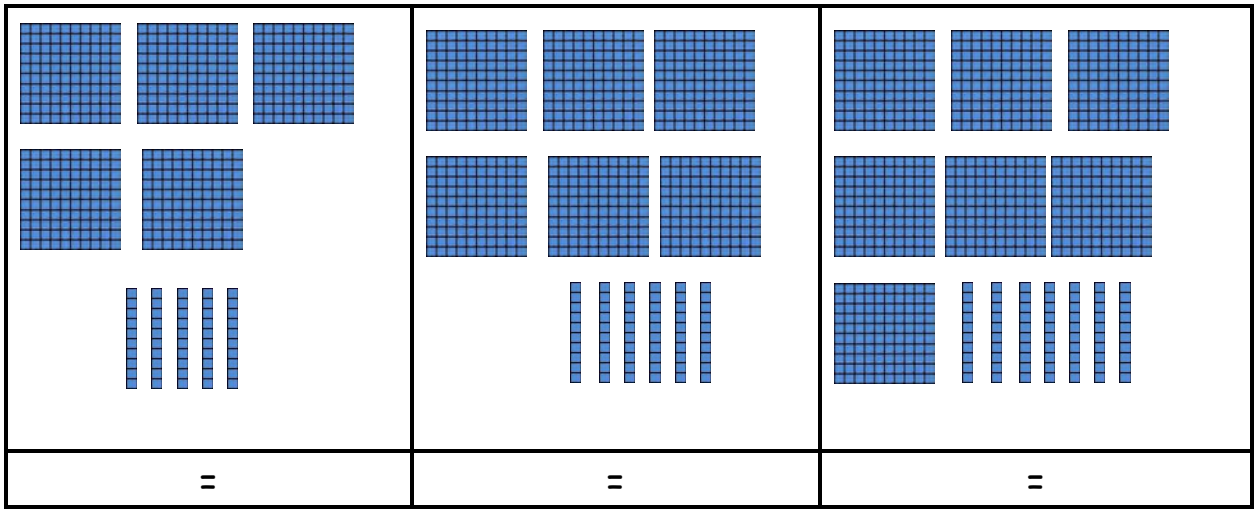

=	=	=

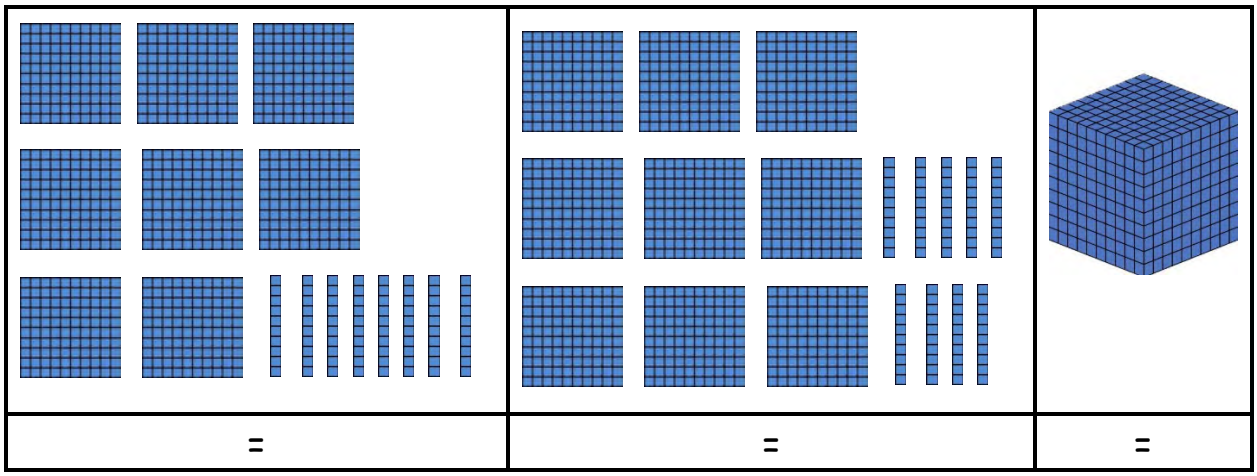

=	=	=

(1-1,000) COUNT

Count how many units there are

Answers

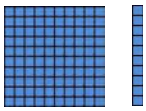	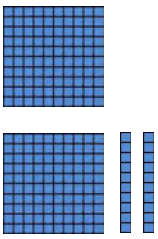	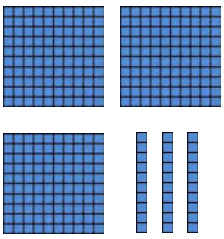	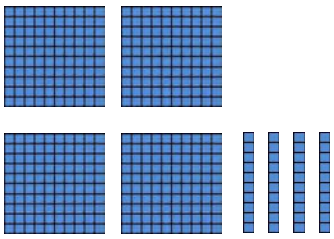
= 110	= 220	= 330	= 440

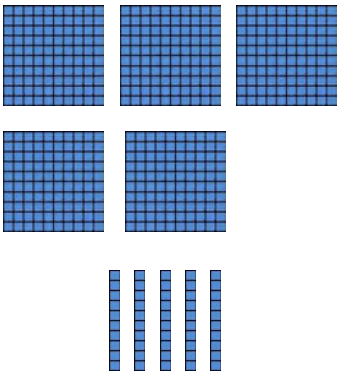	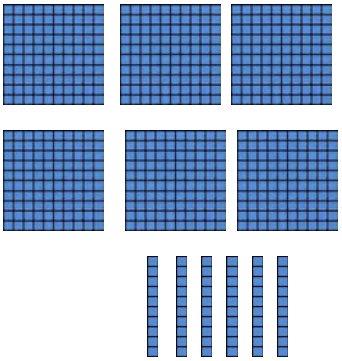	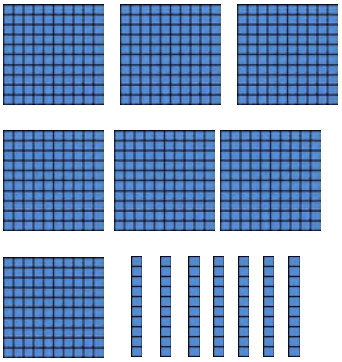
= 550	= 660	= 770

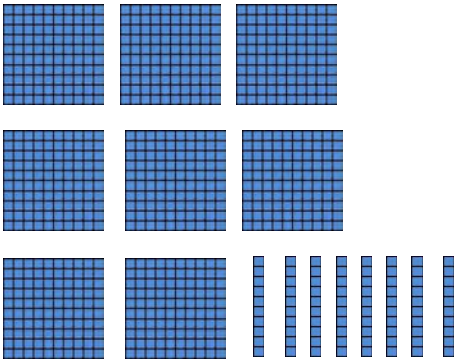	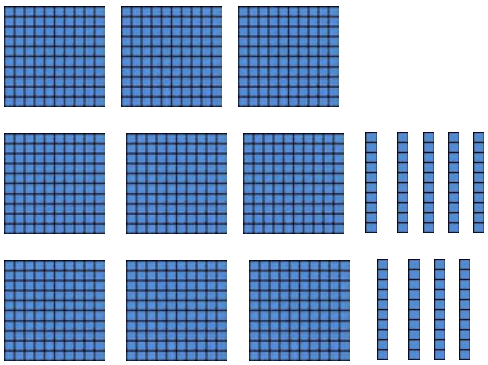	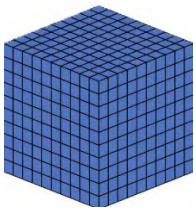
= 880	= 990	= 1,000

(1-1,000) COUNT

Count how many units there are

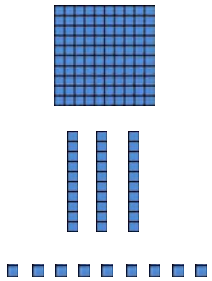	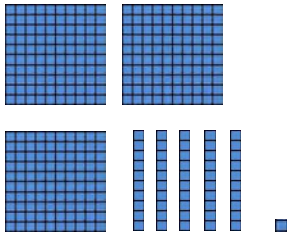	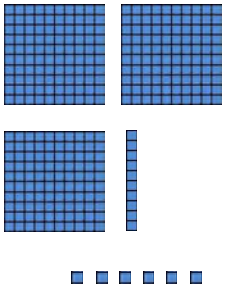	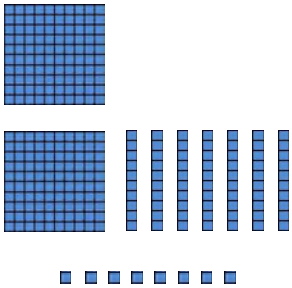
=	=	=	=

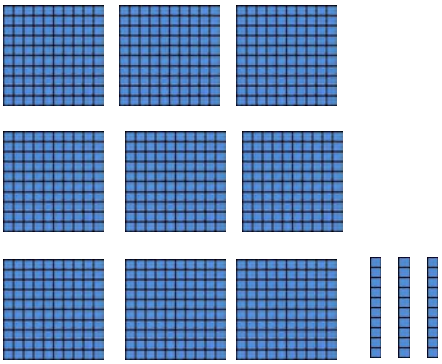	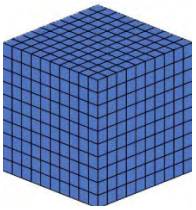	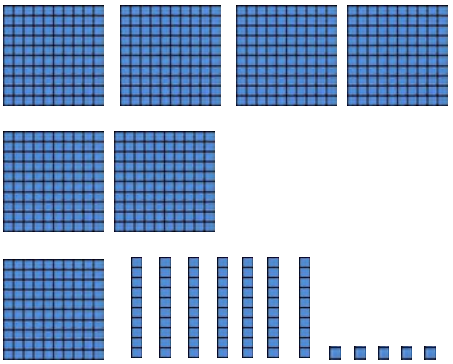
=	=	=

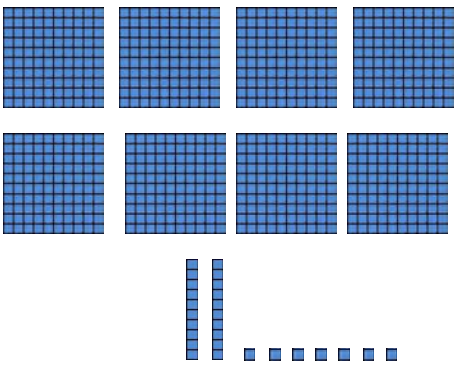	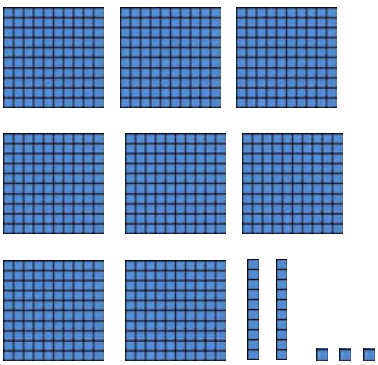	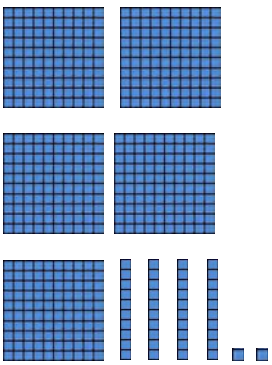
=	=	=

(1-1,000) COUNT

Count how many units there are

Answers

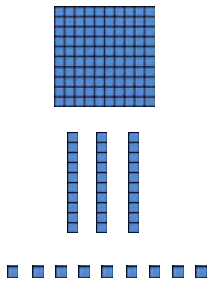	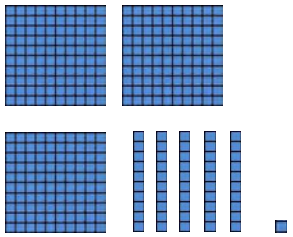	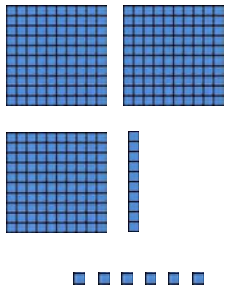	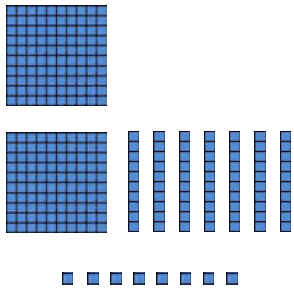
= 139	= 351	= 316	= 278

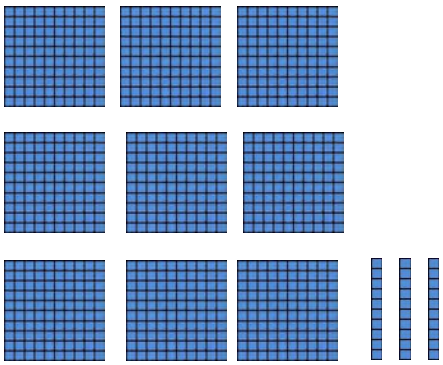	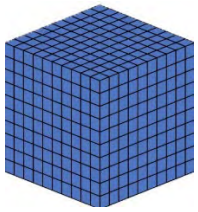	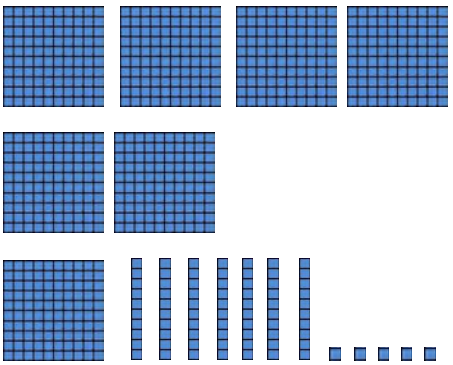
= 930	= 1,000	= 775

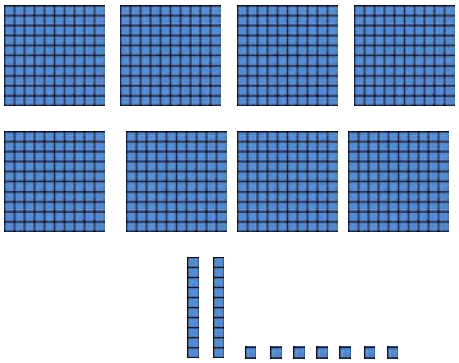	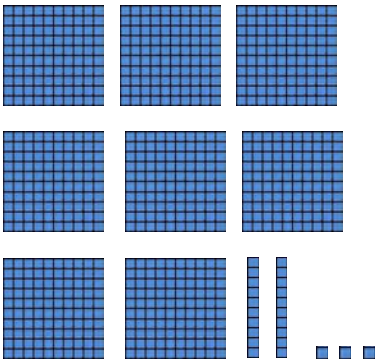	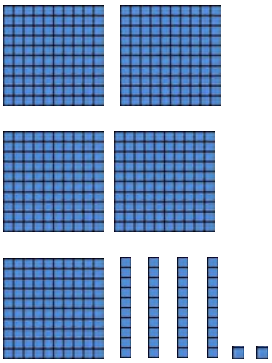
= 827	= 823	= 542

(1-

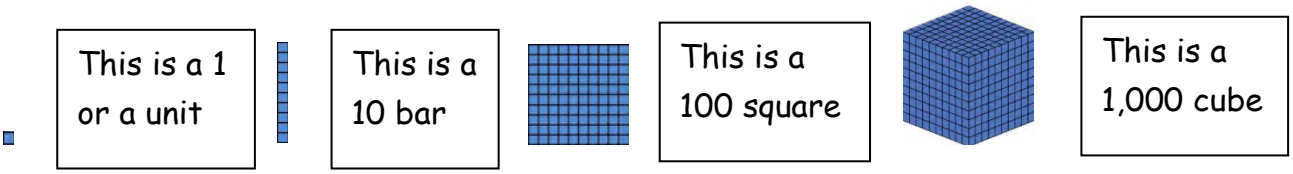

1,000) COUNT

Draw/place 1 units, 10 bars, 100 squares or 1,000 cube for each number

= 139	= 351	= 316	= 278

= 930	= 1,000	= 775

= 827	= 823	= 542