COUNT WITH 1ps

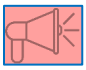

Count in 1s

1	2	3	4	5

6	7	8	9	10

Fill in the missing numbers

1		3	4	

5			8	

5				1

7			4	

COUNT WITH 1ps

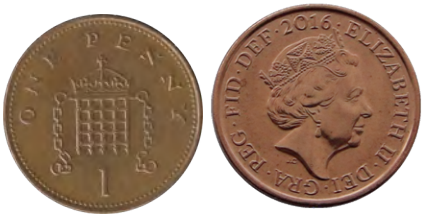

This is 1p

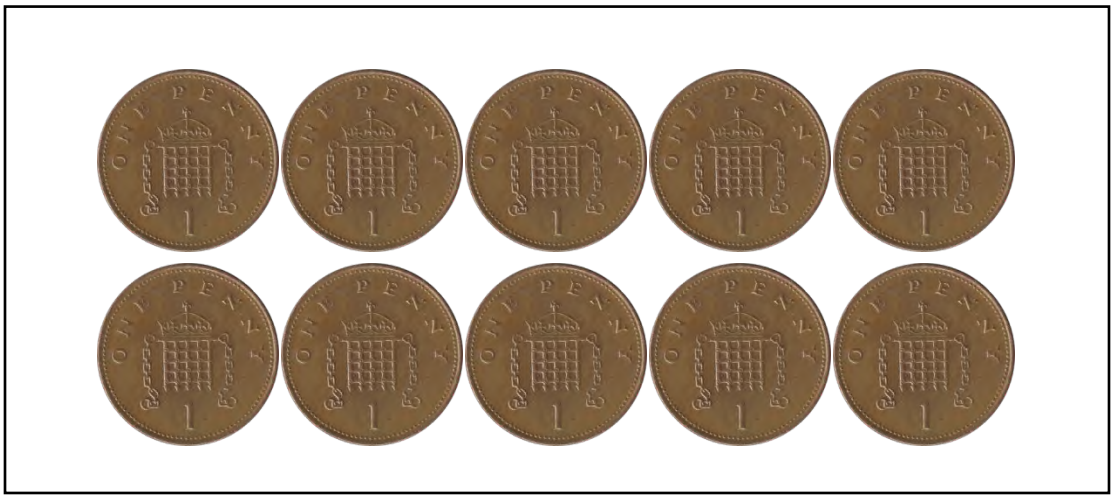

How many pence are there in the box?

p

COUNT WITH 1ps

Answer

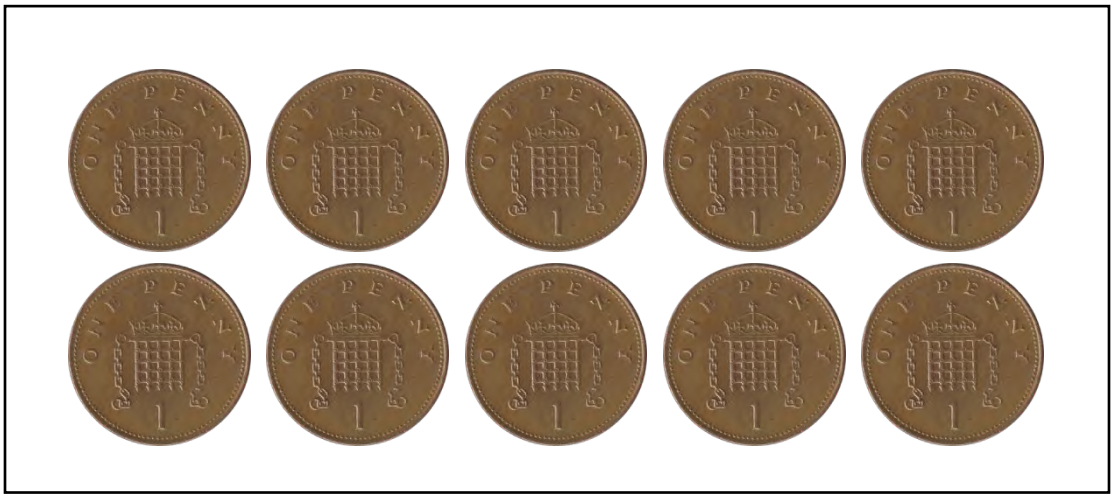

How many pence are there in the box?

10p

COUNT WITH 1ps

How many pence are there in each column?

p		p		p		p
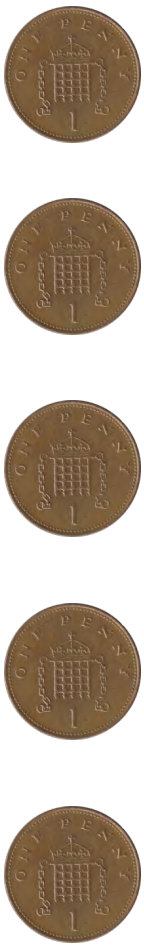		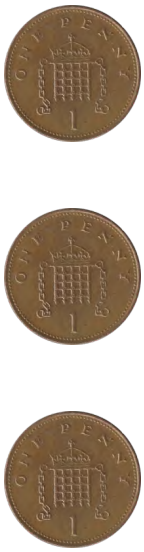		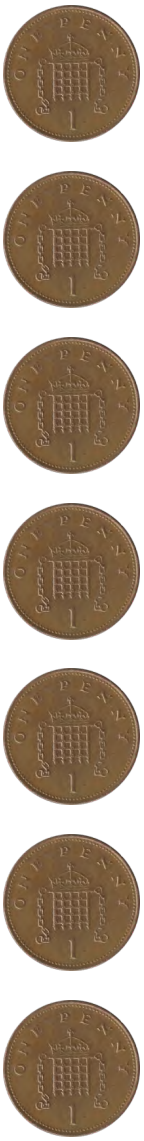		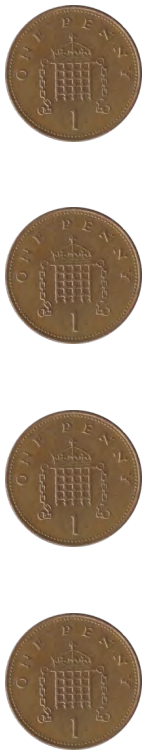
a)		**b)**		**c)**		**d)**

COUNT WITH 1ps

How many pence are there in each column? **Answers**

5p		3p		7p		4p
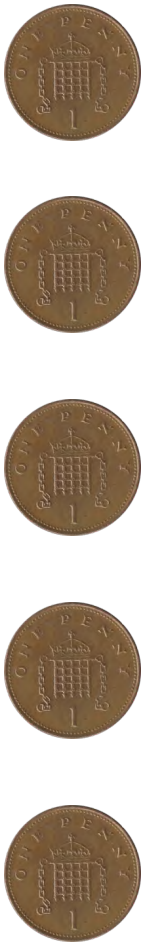		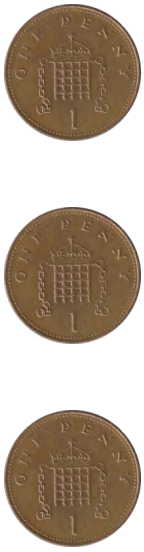		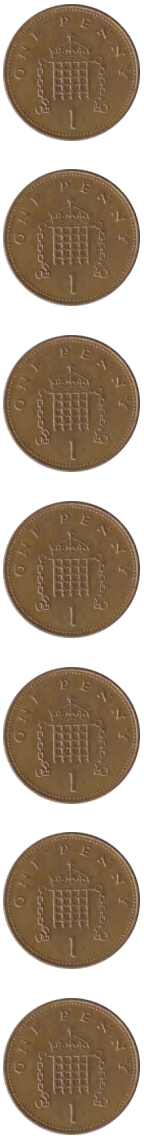		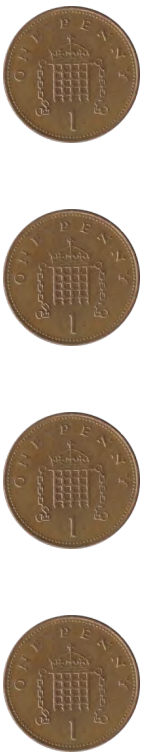
a)		b)		c)		d)