FIND THE CHANGE (5p)

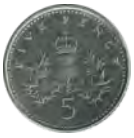

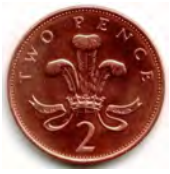

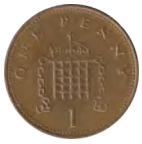

(try to use the least number of coins)

ITEM COST	CHANGE How much?	CHANGE Draw/write the coins you might get back
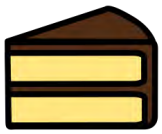 5P	+ 5 5	
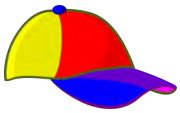 4P	+ 4 5	
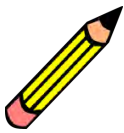 3P	+ 3 5	
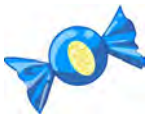 2P	+ 2 5	
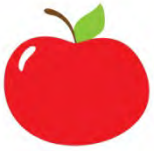 1P	+ 1 5	

FIND THE CHANGE (5p)

Answers

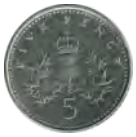

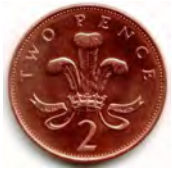

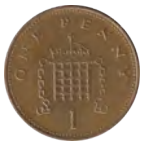

ITEM COST	CHANGE How much?	CHANGE Draw/write the coins you might get back
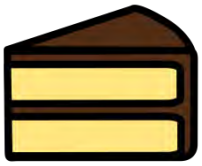 5P	+0 5 → 5	
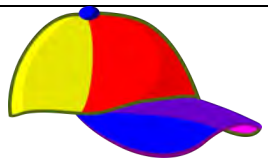 4P	+1 4 → 5	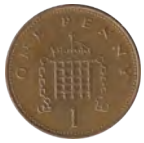
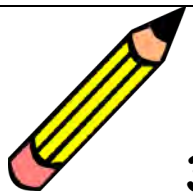 3P	+2 3 → 5	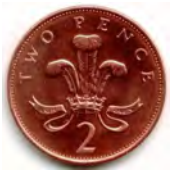
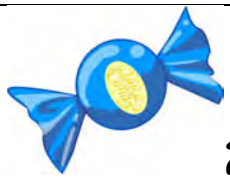 2P	+3 2 → 5	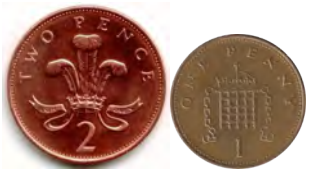
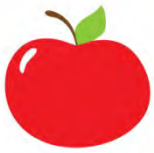 1P	+4 1 → 5	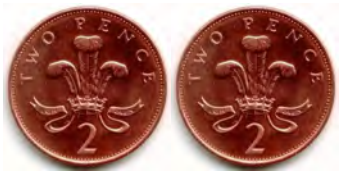